Intersecting Tangents (Angles)

Name: _____

Date: _____

Find x.

1.

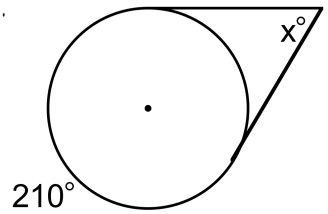

2.

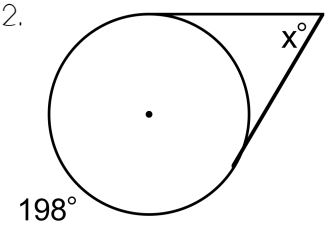

3.

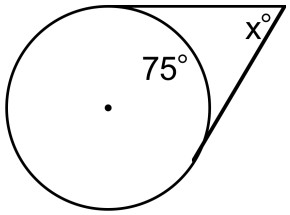

4.

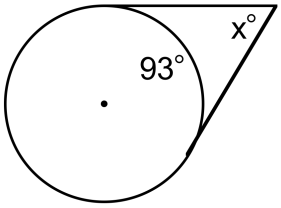

5.

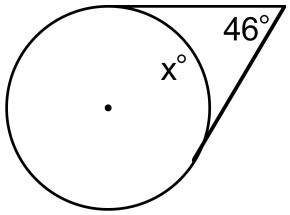

6.

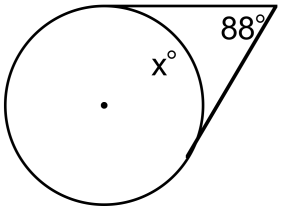

7.

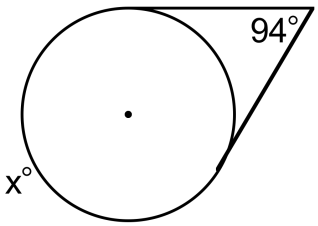

8.

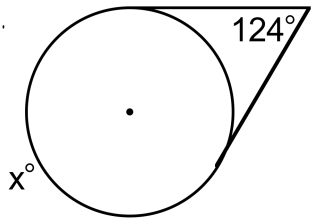

O30° O150° O18° O105° O87° O56° O274° O304° O86° O134° O92°

Intersecting Secants (Angles)

Name: _____

Date: _____

Find x.

1.

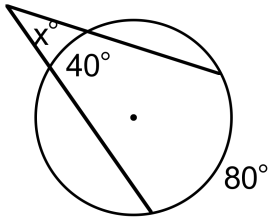

2.

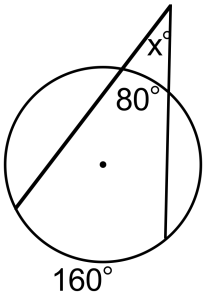

3.

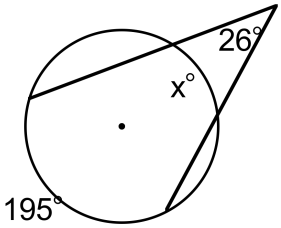

4.

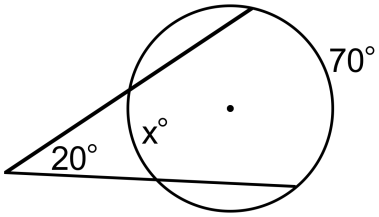

5.

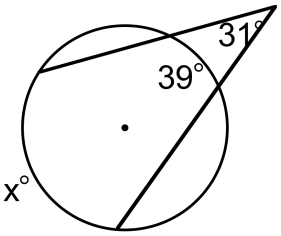

6.

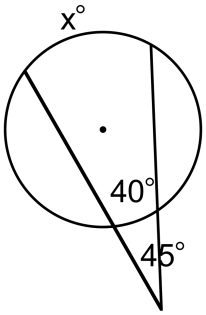

7.

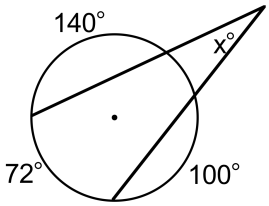

8.

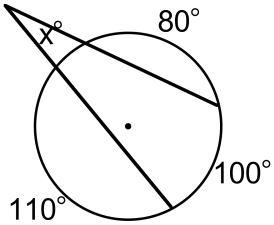

○130° ○12° ○312° ○15° ○30° ○143° ○290° ○40° ○70° ○20° ○101°