# Area of a Circle

Name: _____

Date: _____

Find the area of each circle. Round answers to 2 decimal places.

1.

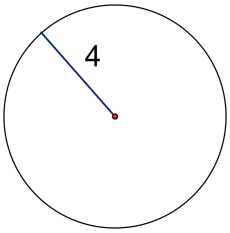


2.

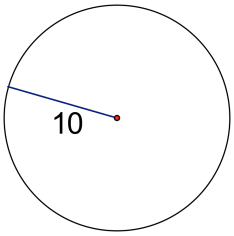


3.

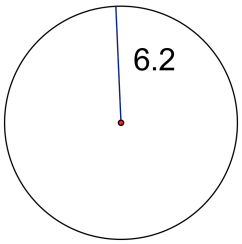


4.

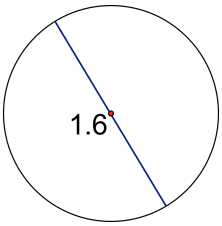


5.

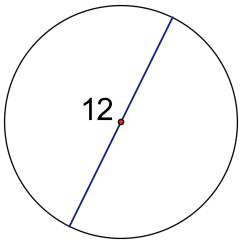


6.

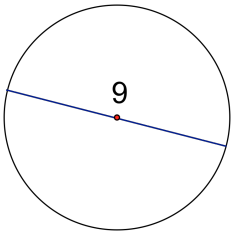


7.

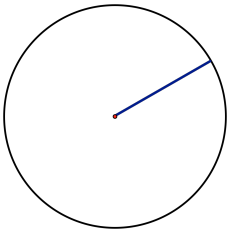

Find the radius if the area is 63.585 $m^2$.

8.

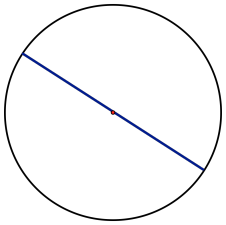

Find the diameter if the area is 2.0096 $ft^2$.

O0.8 O50.24 O4.5 O63.58 O120.70 O2.01 O1.6 O113.04 O63.59 O314

# Area of a Sector

Name: _____

Date: _____

Find the area of the shaded region. Round answers to 2 decimal places.

1.

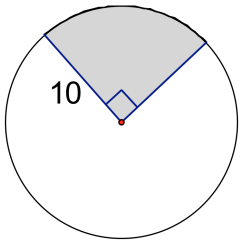


2.

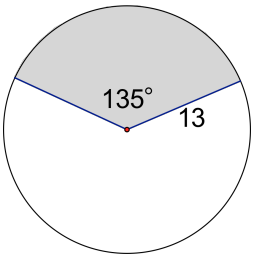


3.

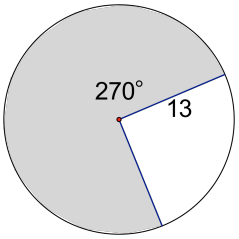


4.

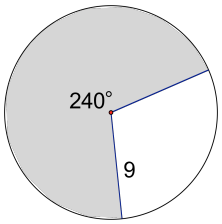


5.

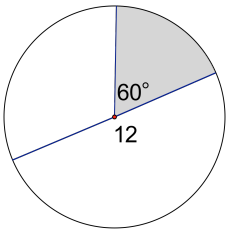


6.

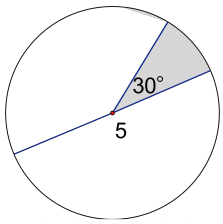


7.

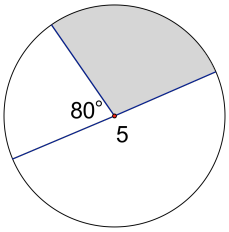


8.

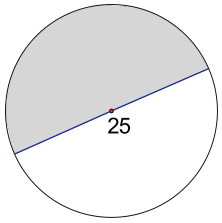


○18.84 ○81.63 ○169.56 ○1.64 ○5.45 ○398.00 ○245.31 ○89.01 ○199.00 ○78.50