Area of an Annulus, etc.

Name: _____

Date: _____

Find the area of the shaded region.

1.

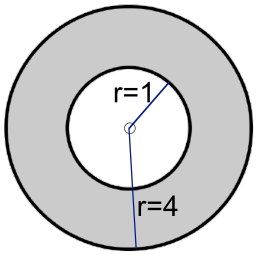

2.

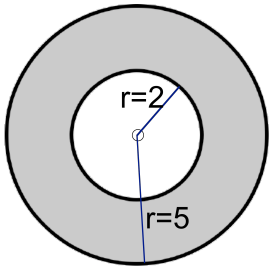

3.

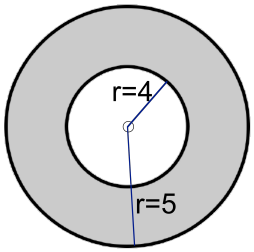

4.

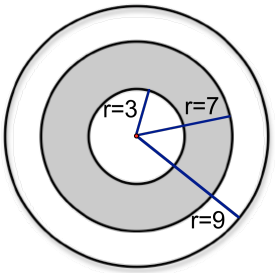

5.

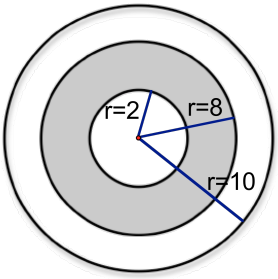

6.

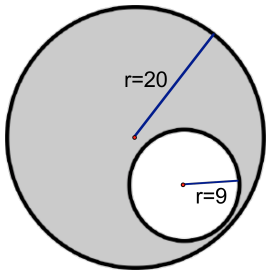

7.

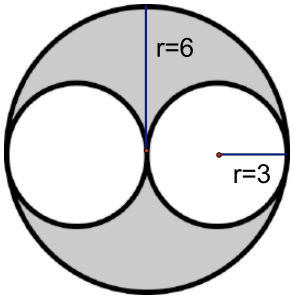

8.

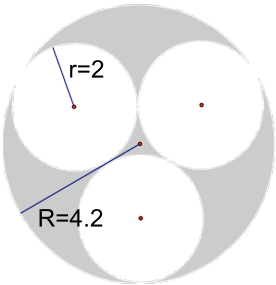

○47.10 ○17.71 ○188.40 ○65.94 ○12.98 ○1001.66 ○125.60 ○56.52 ○9.26 ○28.26