Intersecting Secants (Segments)

Name: _____

Date: _____

Find x. (Remember: you may need to use the Quadratic Formula.)

1.

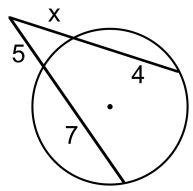

2.

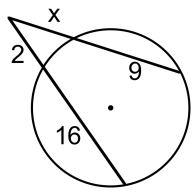

3.

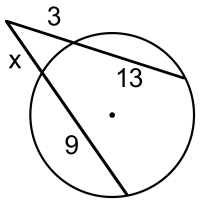

4.

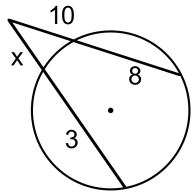

5.

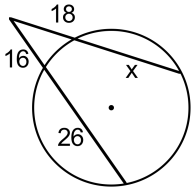

6.

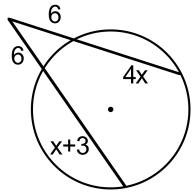

7.

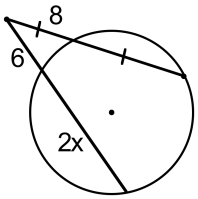

8.

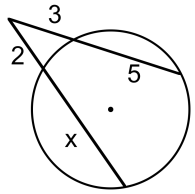

○6 ○ $\frac{-9 \pm \sqrt{13}}{2}$ ○19.3 ○7.67 ○13.7 ○ $\frac{-9 + \sqrt{273}}{2}$ ○ 12 ○1 ○10 ○ $\frac{3}{2}$ ○3