More Inscribed Angles
(Triangles and Quadrilaterals)

Name: _____

Date: _____

Find x.

1.

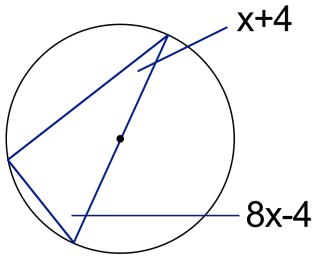

2.

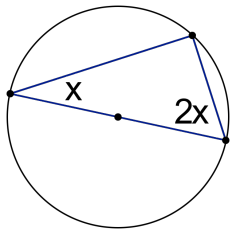

3.

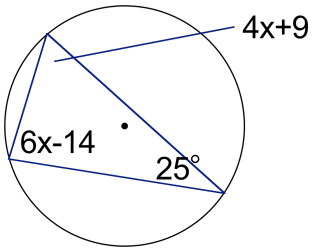

4.

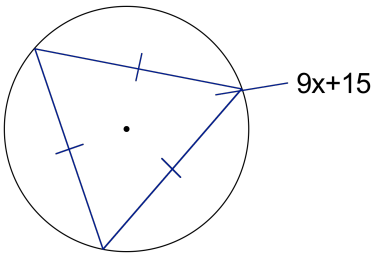

5.

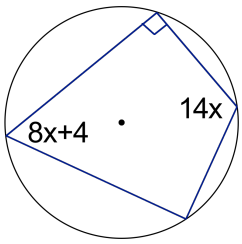

6.

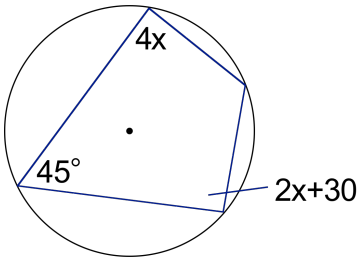

7.

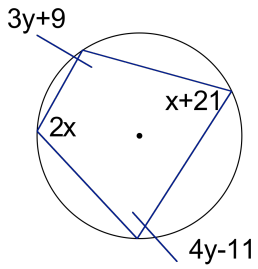

8.

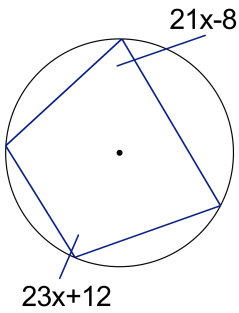

O7 O53 O16 O26 O10 O30 O8 O5 O25 O4 O21